Identify halves, thirds and quarters

Grade 2 Fractions Worksheet

Circle the correct answer for each shape.

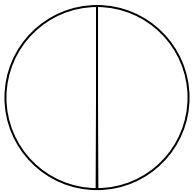	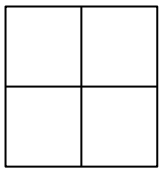	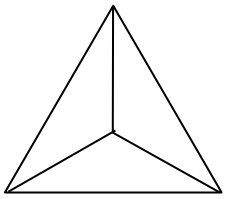
Halves / Thirds / Quarters	Halves / Thirds / Quarters	Halves / Thirds / Quarters
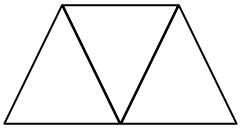	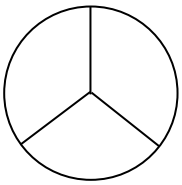	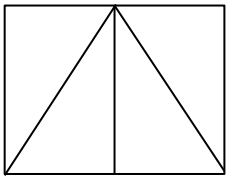
Halves / Thirds / Quarters	Halves / Thirds / Quarters	Halves / Thirds / Quarters
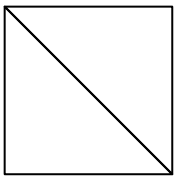	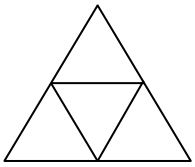	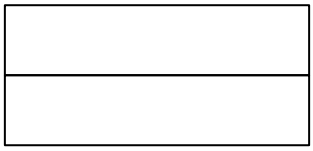
Halves / Thirds / Quarters	Halves / Thirds / Quarters	Halves / Thirds / Quarters
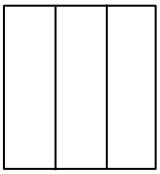	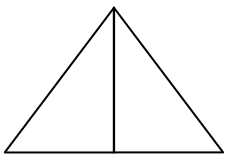	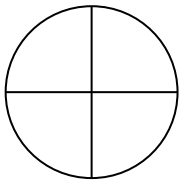
Halves / Thirds / Quarters	Halves / Thirds / Quarters	Halves / Thirds / Quarters

© www.k5learning.com

Answers

Halves	Quarters	Thirds
Thirds	Thirds	Quarters
Halves	Quarters	Halves
Thirds	Halves	Quarters